Name :

Date :

OBJECTIVE -

Butterfly Math Adding Worksheet

Add the butterflies

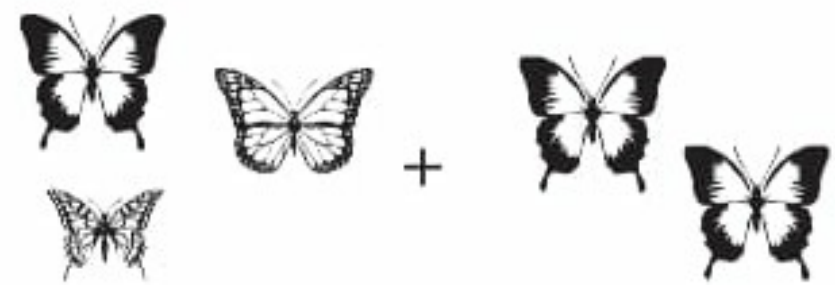

12/65

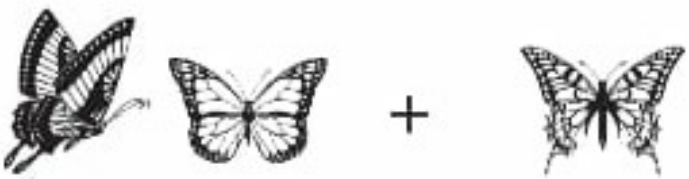

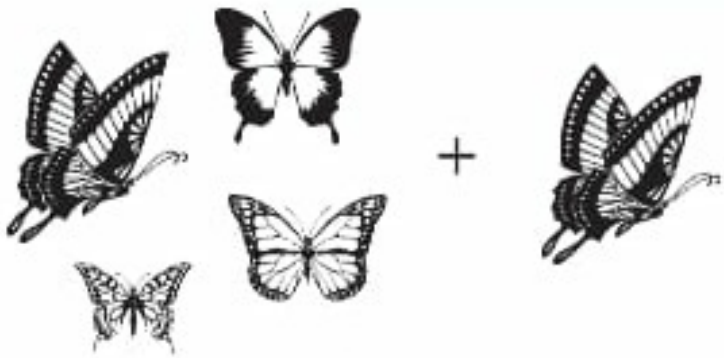

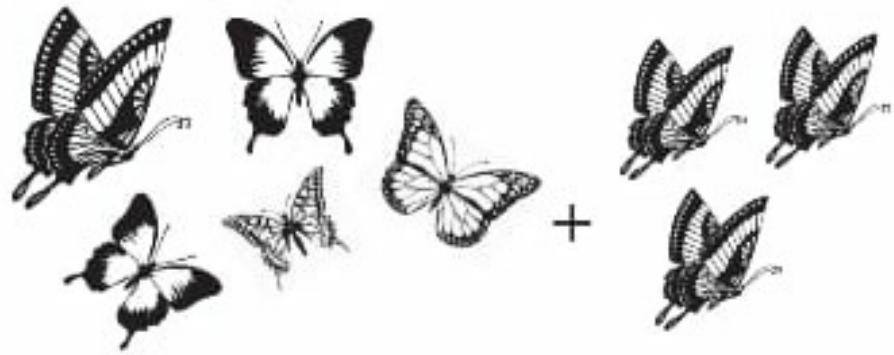

Name :

Date :

The Success Kids
A UNIQUE PLAY SCHOOL

OBJECTIVE -

Addition Worksheet

Add the birds.

23/65

① 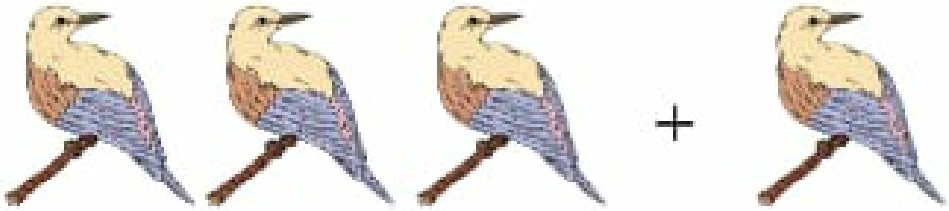 = ...

② 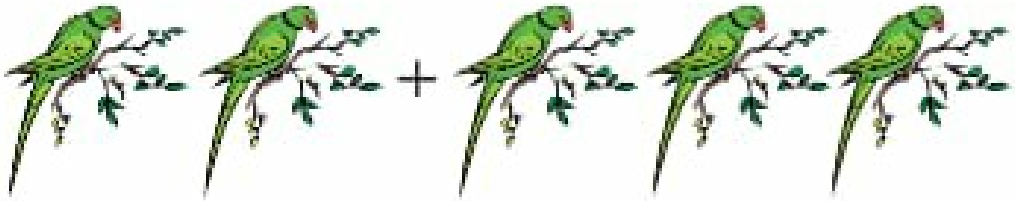 = ...

③ 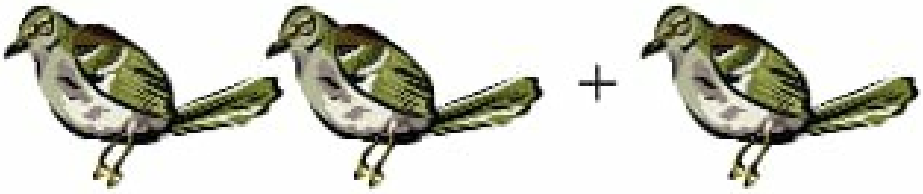 = ...

④ 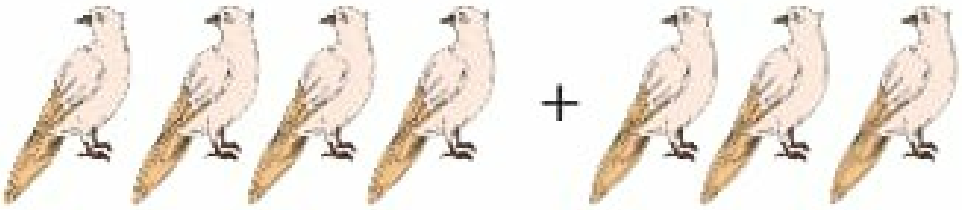 = ...

⑤ 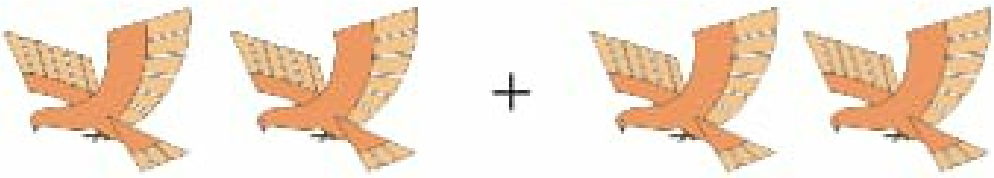 = ...

Name :

Date :

OBJECTIVE -

Counting Worksheet

Count the number of pictures and write the number below the pictur

1.

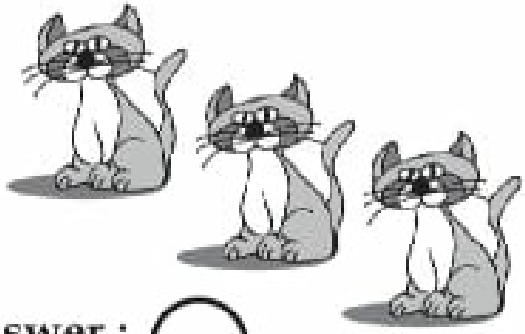

Answer :

2.

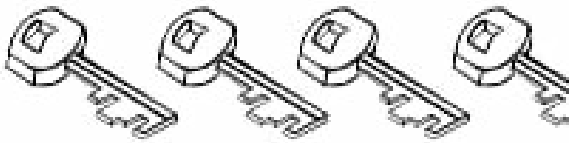

Answer :

3.

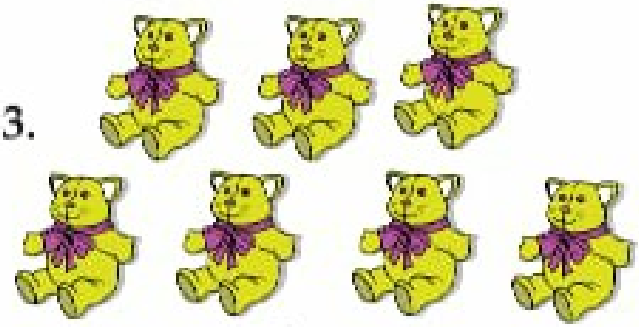

Answer :

4.

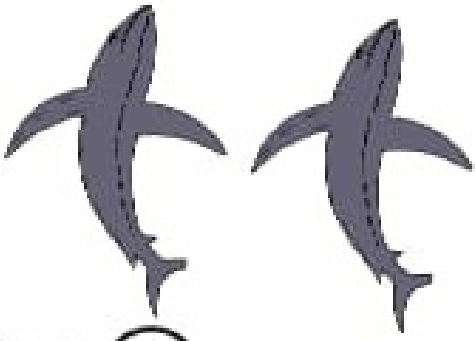

Answer :

5.

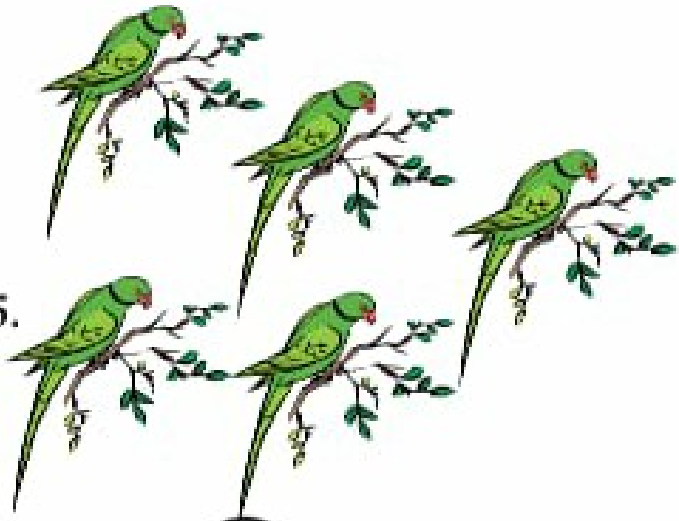

Answer :

6.

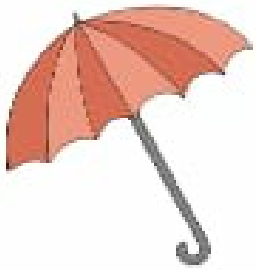

Answer :

Name :

Date :

OBJECTIVE -

Counting Cats Worksheet

Count the pictures and write the number below the pictures.

1.

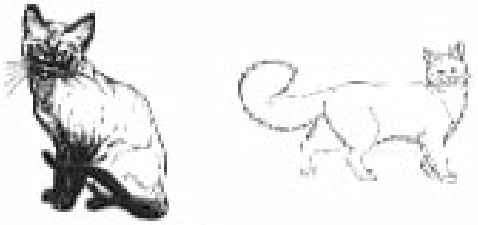

Answer :

2.

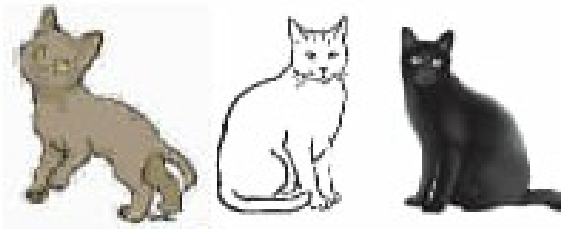

Answer :

3.

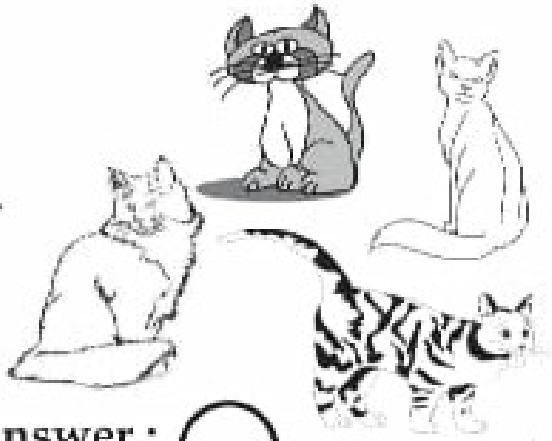

Answer :

4.

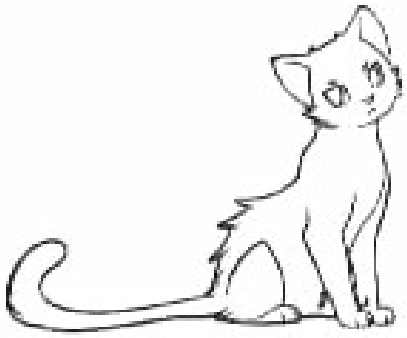

Answer :

5.

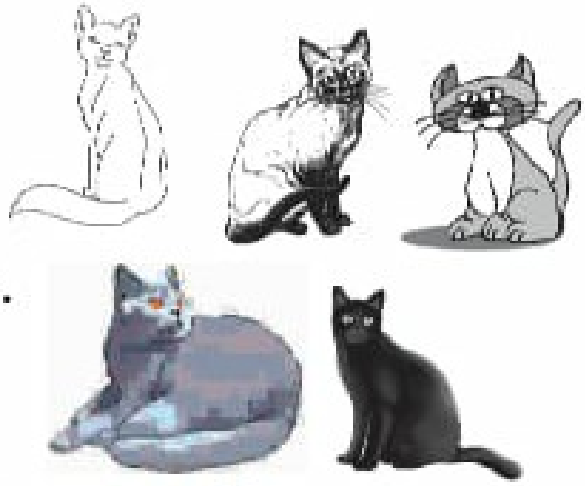

Answer :

6.

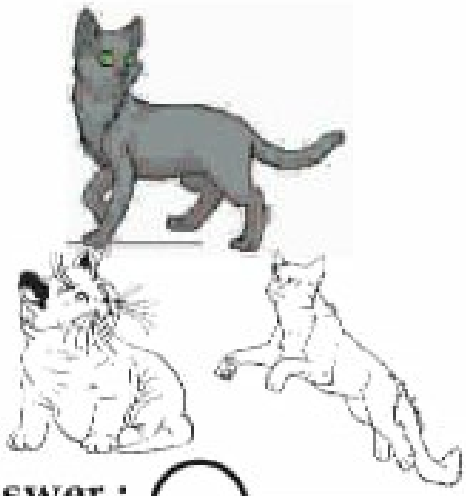

Answer :

Addition

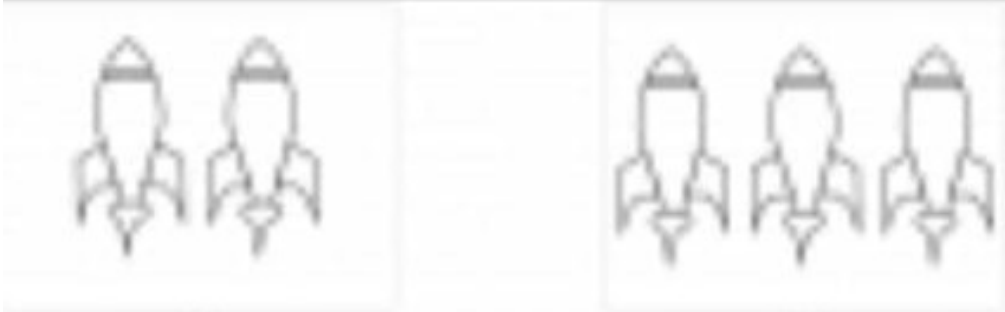

2 + 3 = ☐

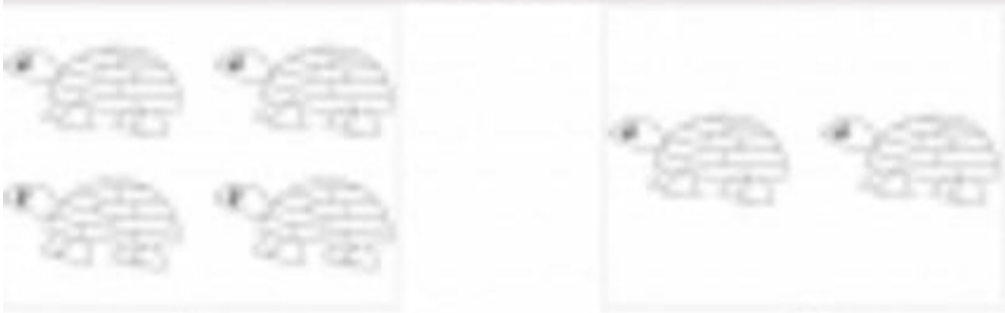

4 + 2 = ☐

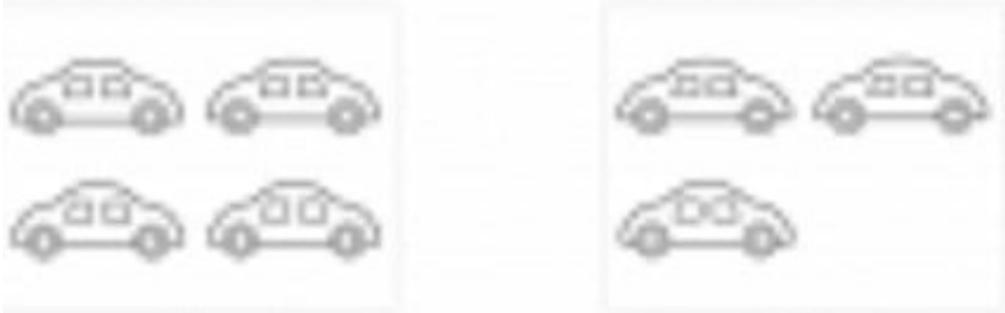

4 + 3 = ☐

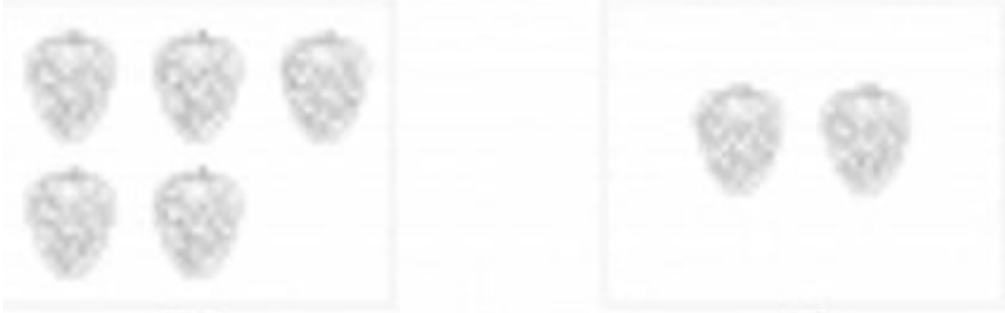

5 + 2 = ☐

Name :

Date :

The Success Kids
A UNIQUE PLAY SCHOOL

OBJECTIVE -

Numbers Worksheet

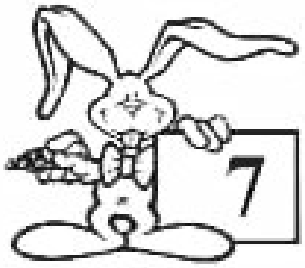

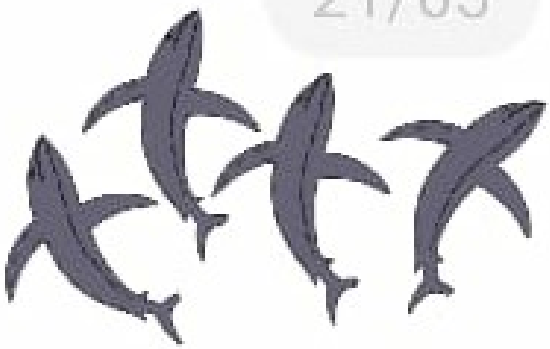

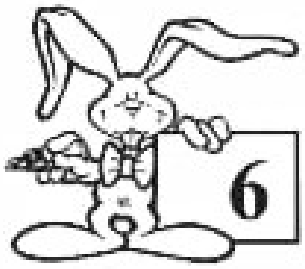

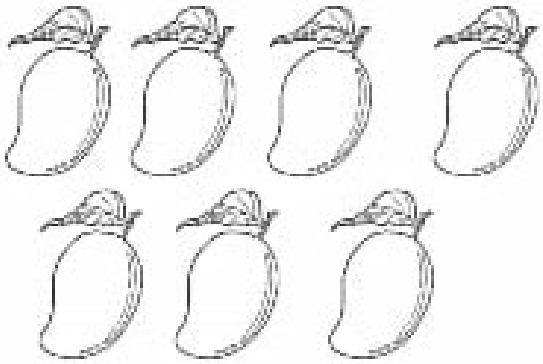

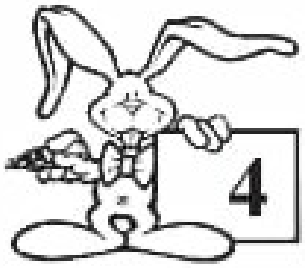

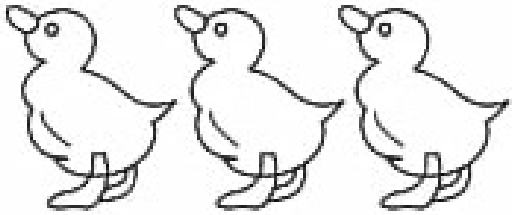

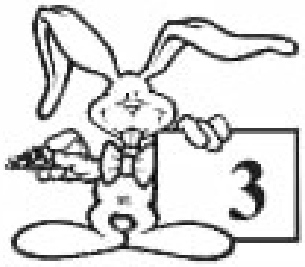

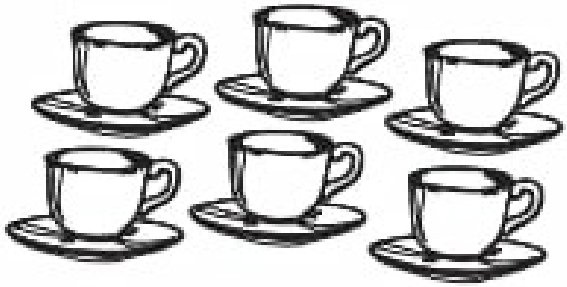

Match the pictures with the correct numbers.

Name :

Date :

OBJECTIVE -

Autumn Fall Worksheet

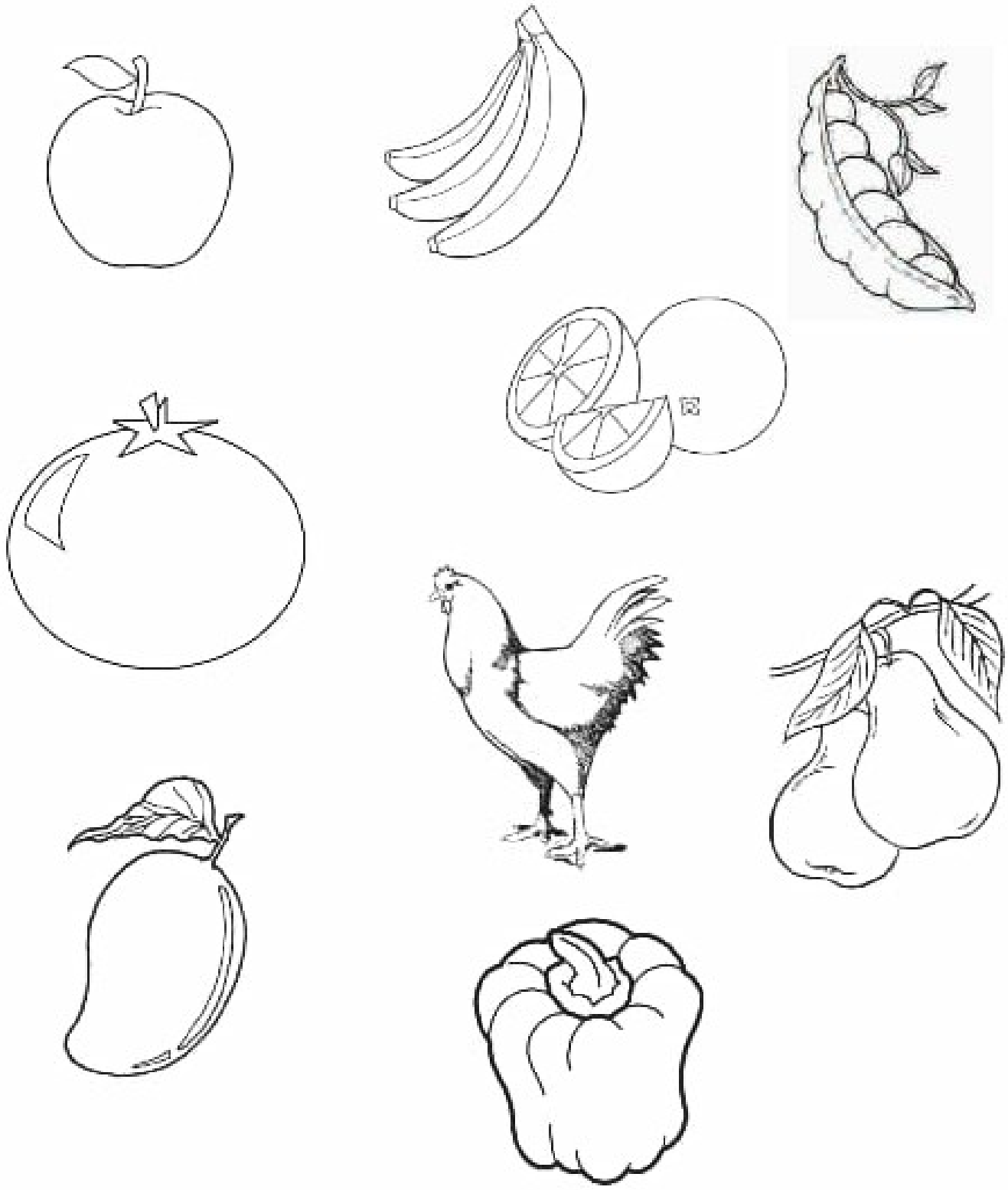

Circle the thing that doesn't belong in the picture.

Name :

Date :

The Success Kids
A UNIQUE PLAY SCHOOL

22/65

OBJECTIVE -

Flowers Worksheet

Count the flowers

1

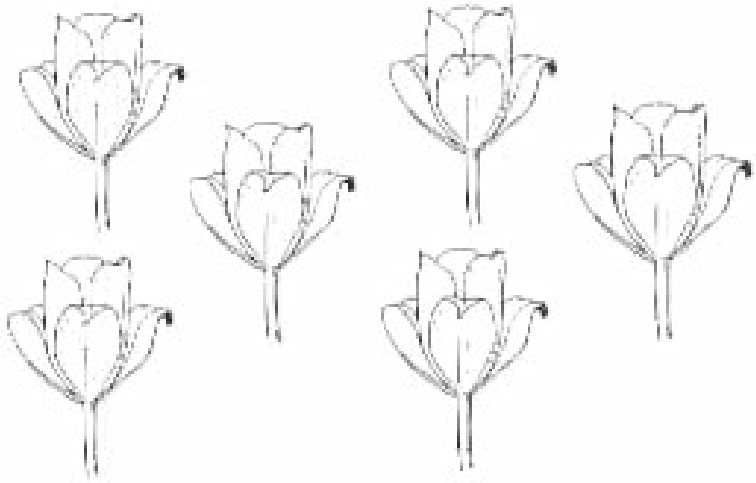

..... flowers

2

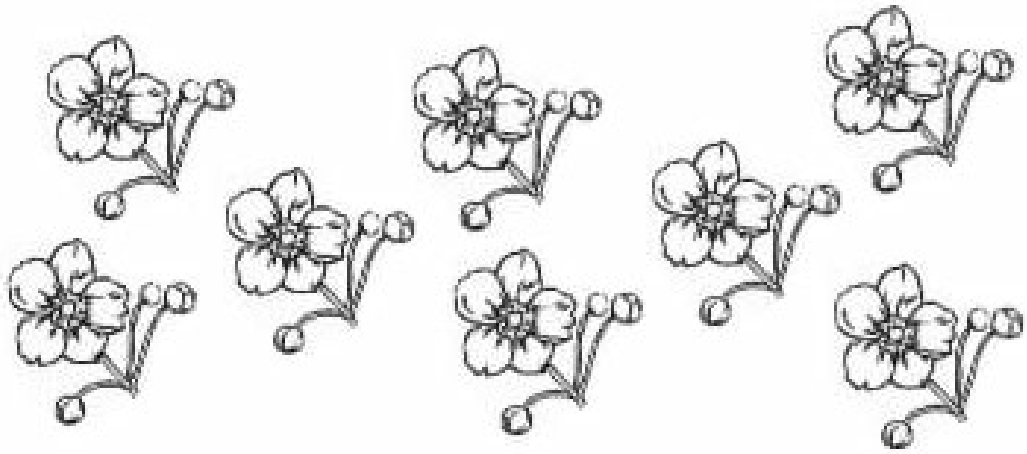

..... flowers

3

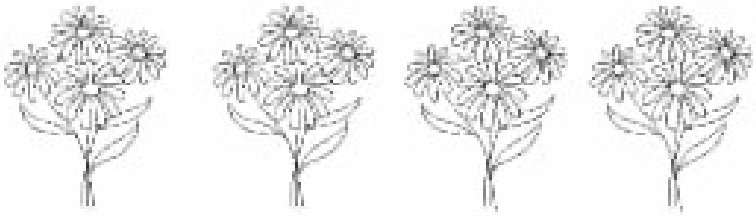

..... flowers